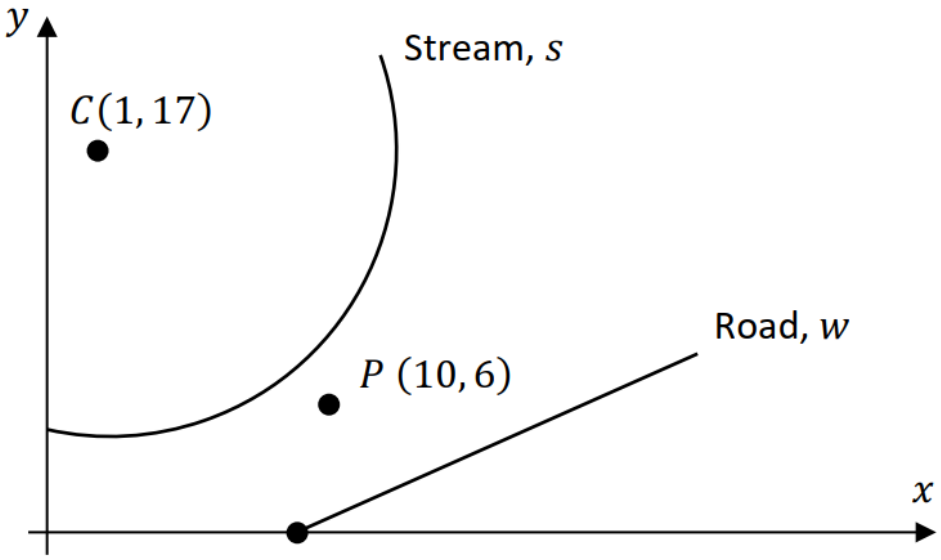

▶ **2024 LCHL Paper 1 – Question 9**

Ameena, Petro, and Fiadh are taking part in an adventure race.

The co-ordinate diagram below shows part of the course for this race.

Each unit on the diagram represents 100 metres.

(a) The arc in the diagram represents part of a stream.
The arc is part of a circle s with centre $C(1,\ 17)$ and radius 12.

(i) Write down the equation of the circle s.

(ii) Ameena is at the point $(a,\ 8)$ on the stream (circle s), where $a \in \mathbb{R},\ a > 0$.

Work out the value of a. Give your answer in surd form.

(iii) Petro is at the point $P(10,\ 6)$.
Work out the shortest distance from the point P to the stream (circle s).

Give your answer correct to the nearest metre.
Remember that each unit on the diagram represents 100 metres.

(b)

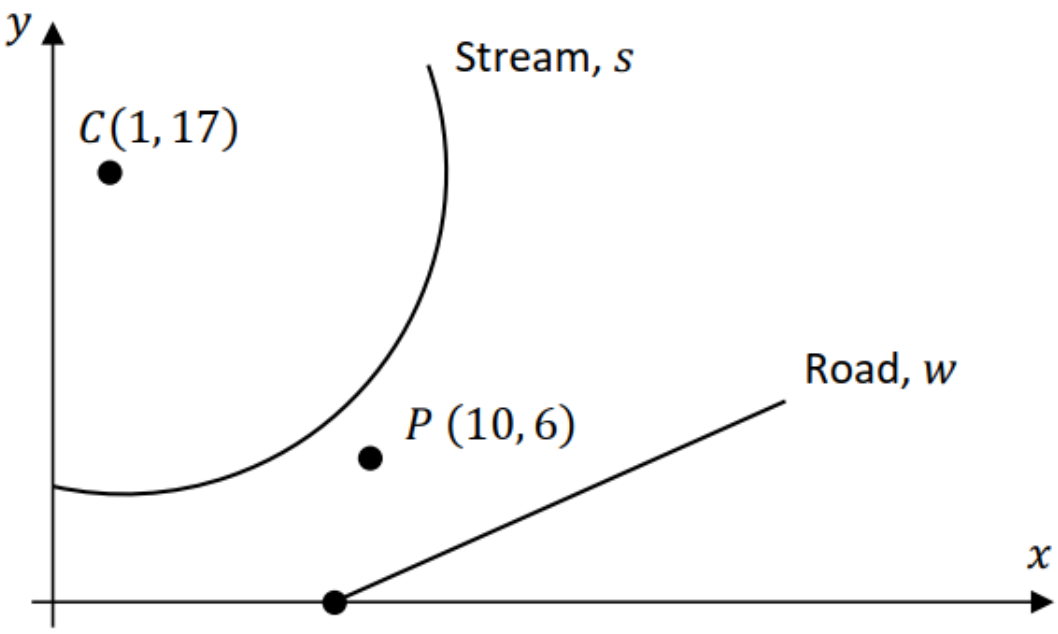

There is a straight path, l, that is not shown on the diagram.

l is parallel to the y-axis, and is a **tangent** to the stream s in the first quadrant.

Write down the equation of this path l. Remember that the radius of s is 12.

The line segment w represents a road, where w has the equation:

$$x - 3y = 9$$

for $0 \leq y \leq 8$.

(c) Find the co-ordinates of the point on the road w that is closest to the point $P(10,\ 6)$.

It might be useful to find the equation of the line through P that is perpendicular to w.

(d) Fiadh is at the point $F(9,\ 0)$ on the road w.

She travels 1200 m along the road w away from the point F, in the first quadrant, and then stops.

Work out the co-ordinates of the point at which she stops. Give each value correct to 1 decimal place. Remember that each unit on the diagram represents 100 metres.